Name: _____ Date: _____

PRE-TEST 12 Numbers to 40

Vocabulary

Fill in the blanks.
Use the words in the box.

make
less than
greater than

1. 9 is _____ 11.

2. 18 is _____ 13.

3. 15 and 2 _____ 17.

Count and write the numbers in the boxes.
Then write the numbers in words.

4.	☆☆☆☆☆ ☆☆☆☆ ☆☆☆☆☆	☐ _____
5.	△△△△△ △ △△△△△	☐ _____
6.	○○○○○ ○○○ ○○○○○	☐ _____
7.	◇◇◇◇◇ ◇◇◇◇◇ ◇◇◇◇◇ ◇	☐ _____
8.	□□□□□ □□□□ □□□□□ □□□□	☐ _____

© Marshall Cavendish International (Singapore) Private Limited.

Name: _____ Date: _____

Concepts and Skills

Fill in the blanks.

9. 2 more than 16 is _____.

10. 5 less than 15 is _____.

11. _____ is 3 more than 13.

12. _____ is 4 less than 17.

Complete the number patterns.

13. 11, 13, _____, 17, _____

14. 20, _____, 16, _____, 12, 10, 8

Problem Solving

Compare.
Fill in the missing numbers.

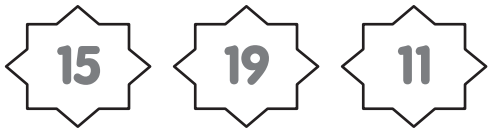

15. _____ is less than 15.

16. _____ is greater than 15.

17. _____ is the greatest.

18. Order the numbers from least to greatest.

_____, _____, _____
least

© Marshall Cavendish International (Singapore) Private Limited.

Name: _____ Date: _____

TEST PREP

12 Numbers to 40

25

Suggested Time: 30 min

Multiple Choice

(5 x 2 points = 10 points)

Fill in the circle next to the correct answer.

1. What number does the place-value chart show?

Tens	Ones
3	2

Ⓐ five Ⓑ twenty-three

Ⓒ thirty Ⓓ thirty-two

2. Which two numbers have a 3 in the tens place?

Ⓐ 13, 34 Ⓑ 37, 30 Ⓒ 33, 23 Ⓓ 30, 15

3. 30 is _____ tens and 10 ones.

Ⓐ 2 Ⓑ 3 Ⓒ 20 Ⓓ 30

4. 28 is less than _____ but more than _____.

Ⓐ 25, 27 Ⓑ 29, 31 Ⓒ 35, 30 Ⓓ 36, 26

5. What is the missing number in the number pattern?

15, 20, 25, 30, _____

Ⓐ 31 Ⓑ 32 Ⓒ 34 Ⓓ 35

© Marshall Cavendish International (Singapore) Private Limited.

Name: _____ Date: _____

Short Answer

(5 x 2 points = 10 points)

Follow the directions.

6.

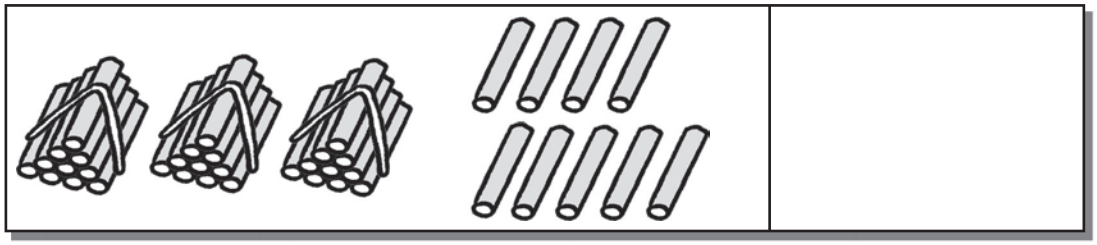

Count.
Then write the number.

7. Write the number in words.

40	

8.

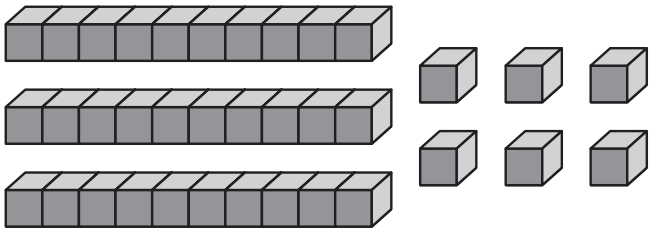

Write the missing numbers.

_____ tens _____ ones

© Marshall Cavendish International (Singapore) Private Limited.

Name: _____ Date: _____

9. Write the missing number.

_____ is 5 more than 18.

10. Complete the number pattern.

18, _____, 22, _____, 26, 28

Extended Response

(Questions 11 to 13: 3 x 1 point = 3 points,
Question 14: 2 points)

Look at the numbers.
Fill in the blanks.

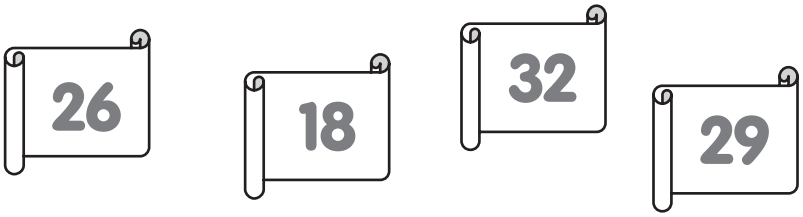

11. _____ is 6 more than 26.

12. _____ is 3 less than 29.

13. The greatest number is _____.

14. Order the numbers from least to greatest.

least

© Marshall Cavendish International (Singapore) Private Limited.